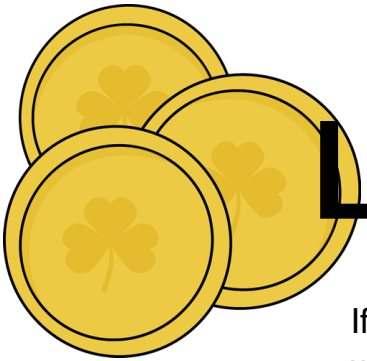

Count Your Leprechaun Gold

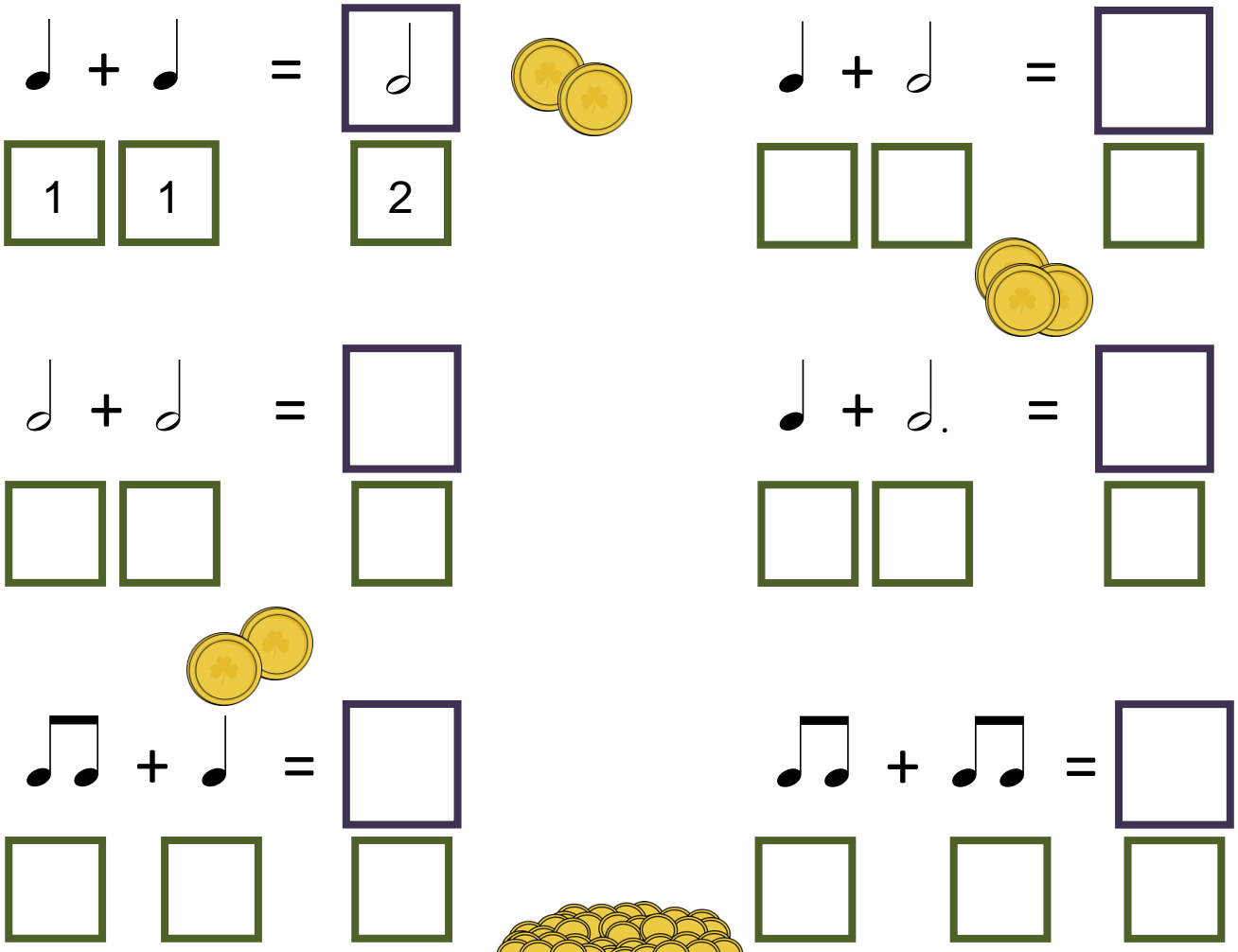

If each of the notes below represented leprechaun gold, how much gold would you have?

Write the counts beneath each note below and then draw a note that completes the equation. The first example is completed for you.

Copyright © 2015 EarTrainingandImprov.com. All rights reserved. For use in the home, public or charter school, and music studio of independent private music educators.
Images used with permission from mycutegraphics.com. Not permitted for use in other settings without the expressed written permission of the publisher.